Count forwards and backwards and write numbers to 20 in numerals and words

1

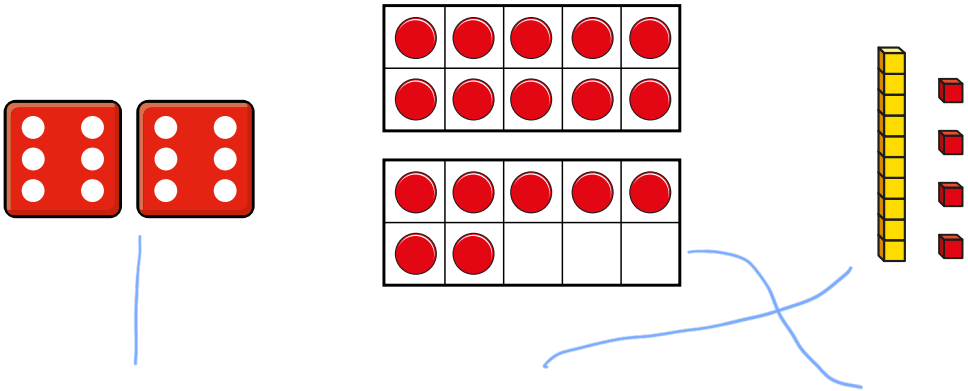

Match the picture to the numeral.

12 14 17

2

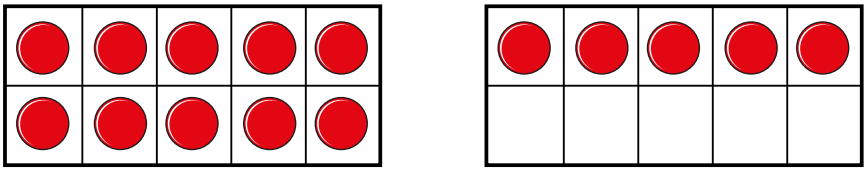

Here is a number.

a) What is the number?

15

b)

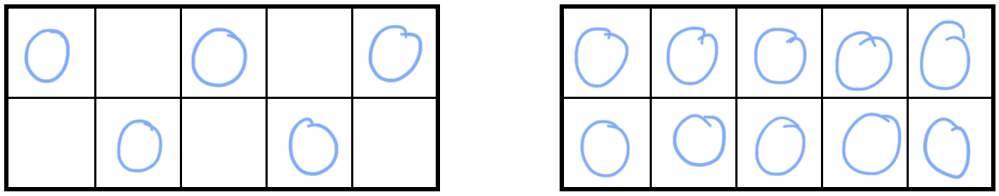

Use counters and ten frames.

Make this number in a different way.

Draw your counters.

E.g

3 Write the numerals in words.

a) 12 twelve

b) 13 thirteen

c) 15 fifteen

d) 18 eighteen

e) 20 twenty

4 Complete the number tracks.

10	11	12	13	14	15	16	17	18	19

9	10	11	12	13	14	15	16	17	18

18	17	16	15	14	13	12	11	10	9

© White Rose Maths 2019